NAME: TEACHER:

CLASS & SECTION: DATE:

TIME: O'CLOCK

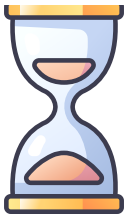

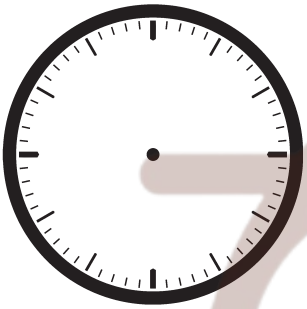

Write the time on the clocks below:

3:00

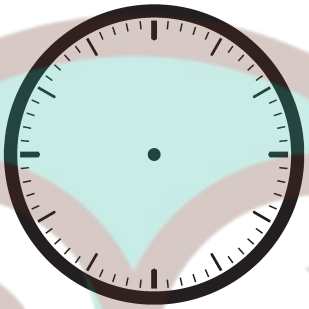

4:00

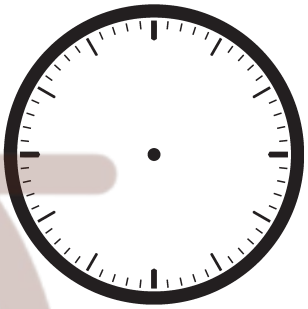

9:00

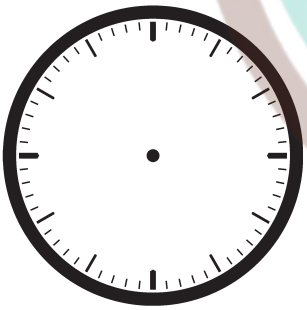

12:00

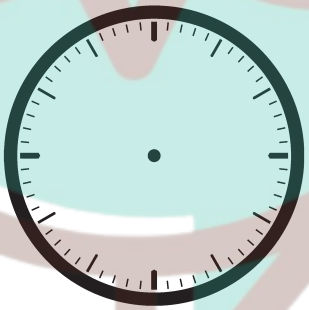

6:00

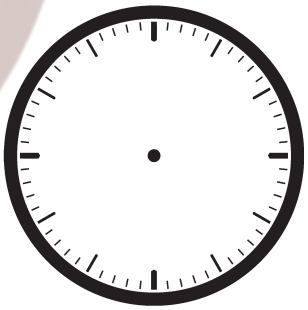

11:00

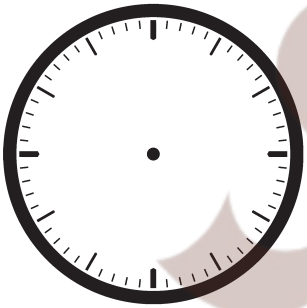

7:00

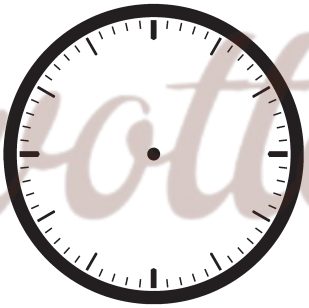

1:00

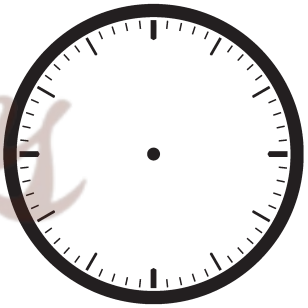

2:00

Swotters

NAME: TEACHER:

CLASS & SECTION: DATE:

WHAT TIME IS IT?

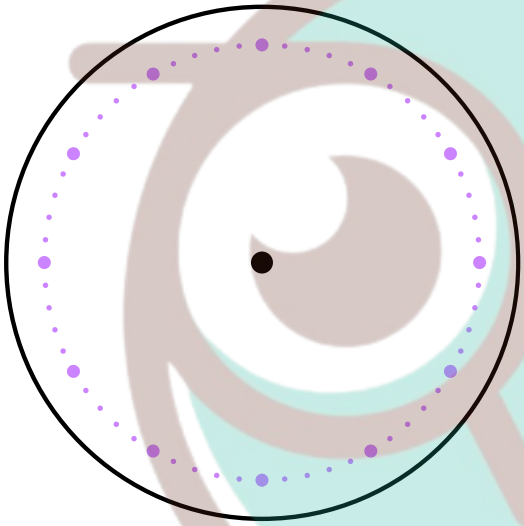

Read the time from the digital clocks.
Can you set the correct time on the analog clocks by drawing the correct hands?

3:30

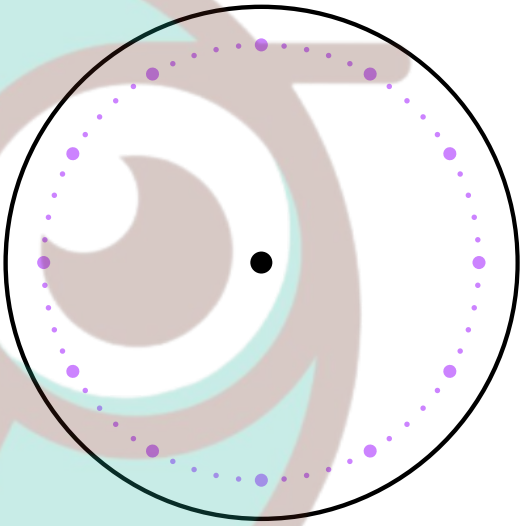

11:00

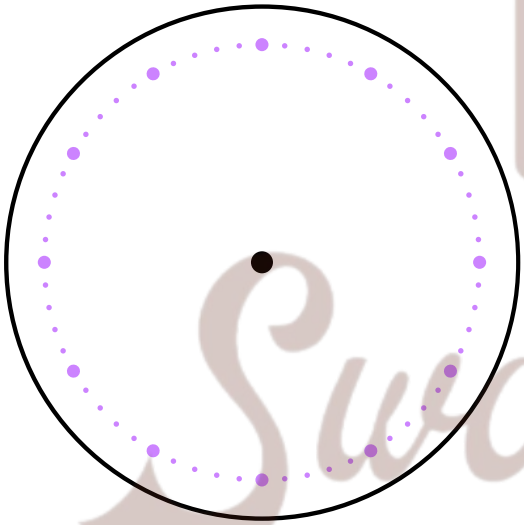

7:00

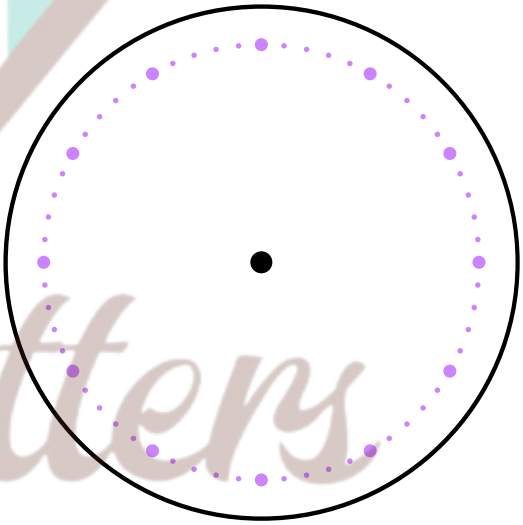

2:45

NAME: TEACHER:

CLASS & SECTION: DATE:

Stage 1 Maths: Time Analog

1

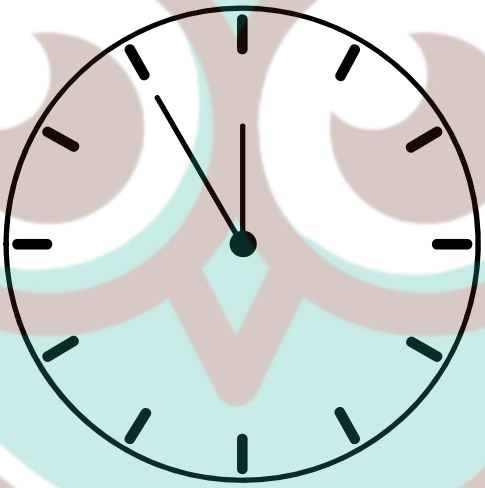

Write the numbers around the clock face in the correct position: /1

2

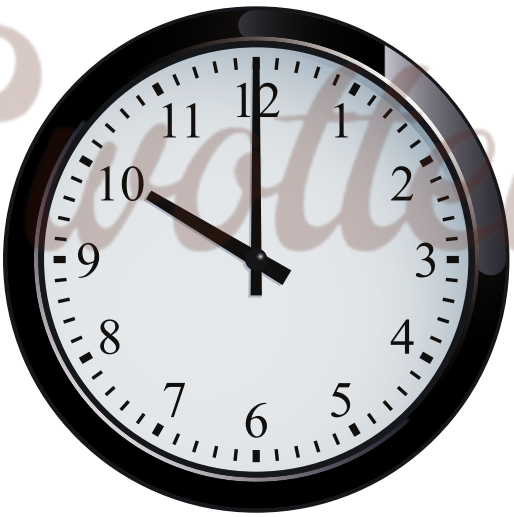

Using a RED pencil, circle the HOUR hand. Using a BLUE pencil, circle the MINUTE hand. /2

NAME: TEACHER:

CLASS & SECTION: DATE:

Stage 1 Maths: Time Analog

3

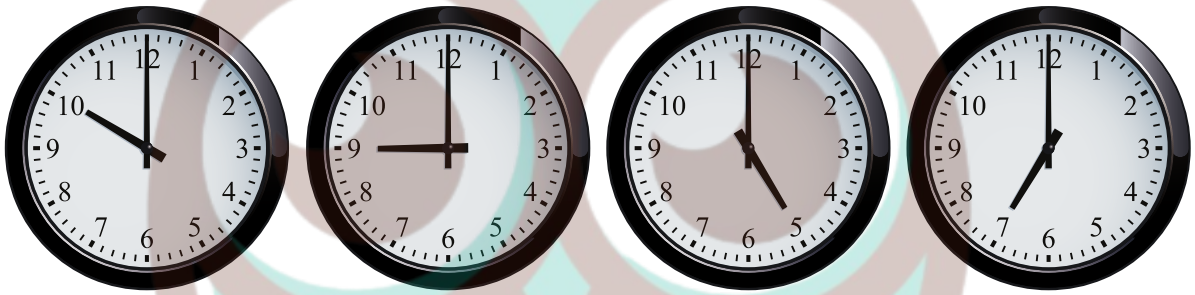

Circle the clock face that shows 9pm:

/1

4 Show the times on the clock faces below, using the hour and minute hands to the correct length:

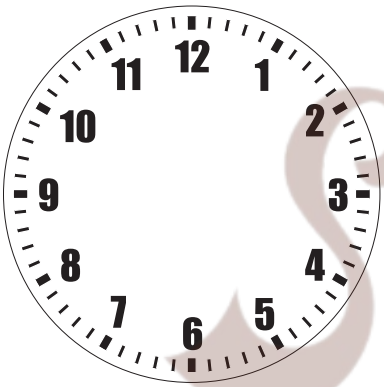

3 o'clock

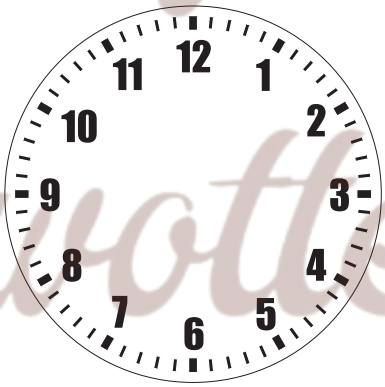

6 o'clock

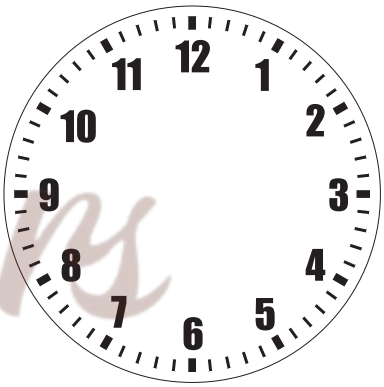

10 o'clock

NAME: TEACHER:

CLASS & SECTION: DATE:

Hands of a Clock

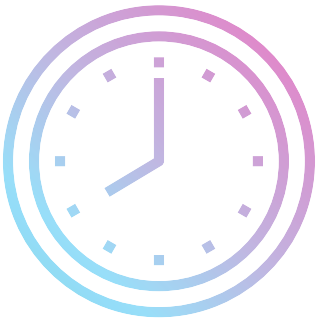

Draw the hour and minute hand on the clock to show the given time.

4:00

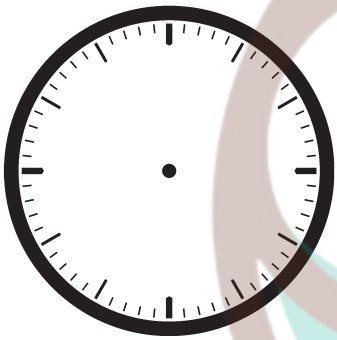

7:00

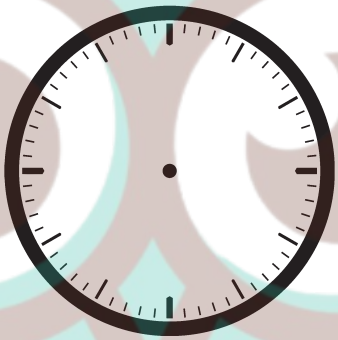

11:00

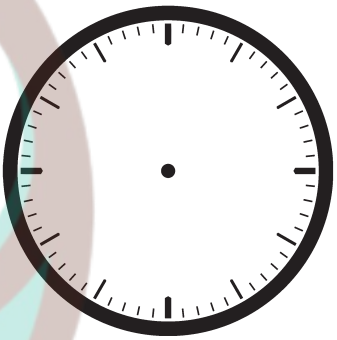

2:30

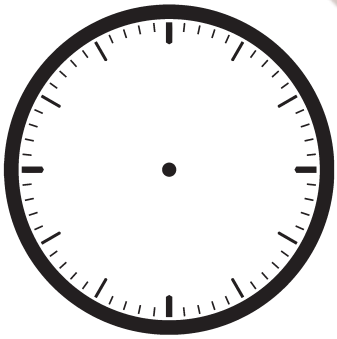

10:30

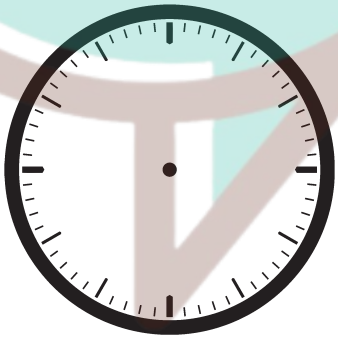

12:30

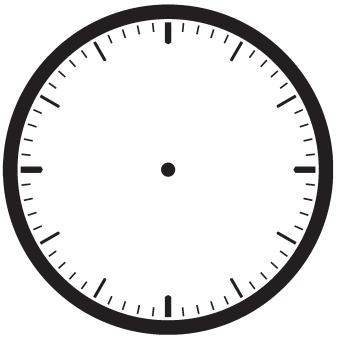

1:15

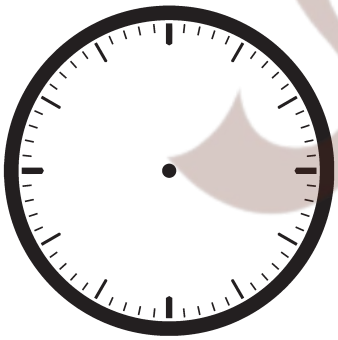

6:15

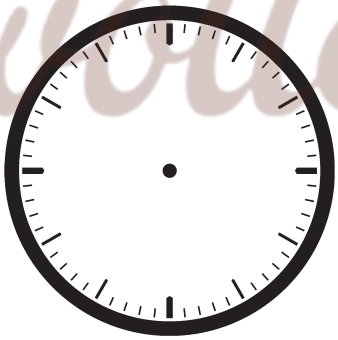

5:15

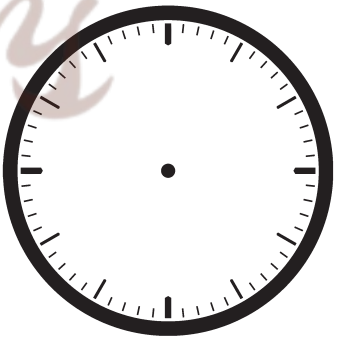

Swotters

NAME: _____ TEACHER: _____

CLASS & SECTION: _____ DATE: _____

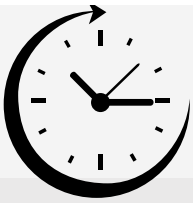

TELL THE TIME

KINDERGARTEN: ON THE HOUR

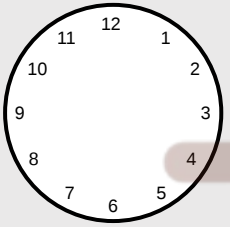

Analog

Digital

:

Written

Four o'clock

_____

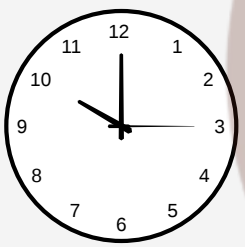

Analog

Digital

:

Written

_____

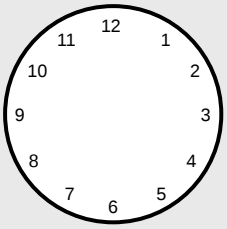

Analog

Digital

12:00

Written

_____

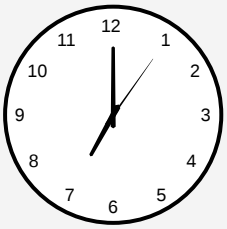

Analog

Digital

:

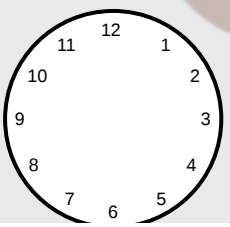

Written

_____

Analog

Digital

:

Written

1 o'clock

Swotters

NAME: _____ TEACHER: _____

CLASS & SECTION: _____ DATE: _____

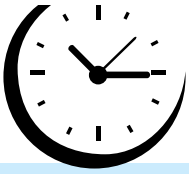

TELL THE TIME

Instructions: Fill in the blanks:

Analog	Digital	Written
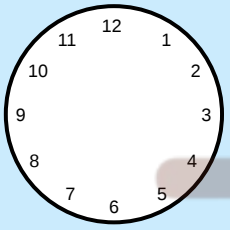	:	Seven fifty-five
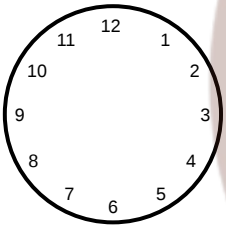	1:10	
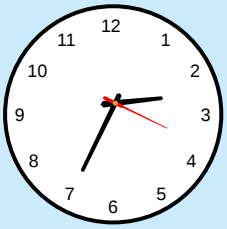	:	
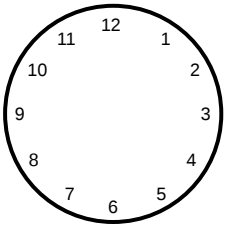	:	Twenty to eleven
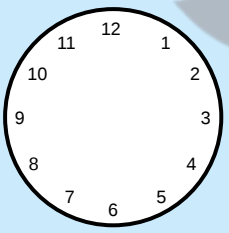	4:05	

Swotters

NAME: _____ TEACHER: _____

CLASS & SECTION: _____ DATE: _____

TELL THE TIME!

Get out your pencils and let's draw the time!

Instructions: Read the items below and draw the hands on the clocks.

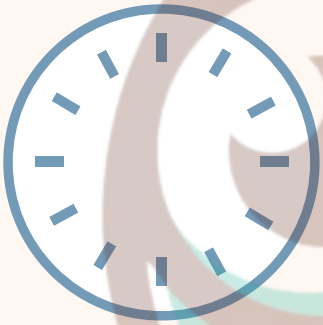

1.

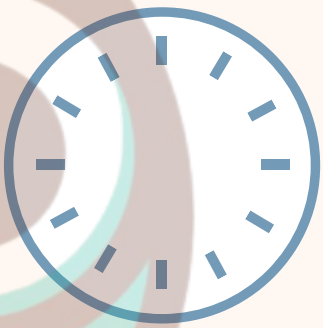

Draw 8:00 AM

2.

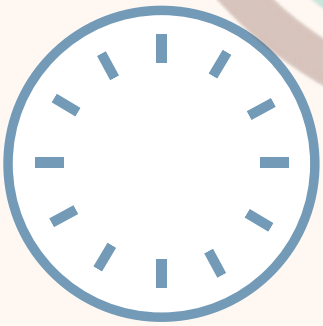

Draw 10:00 PM

3.

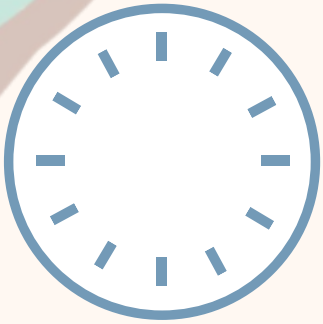

Draw 2:30 PM

4.

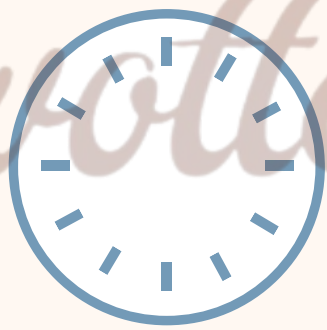

Draw 5:45 PM

5. Draw 12 AM

NAME: _____ TEACHER: _____

CLASS & SECTION: _____ DATE: _____

The Neighborhood Babysitting Club

Elena, Jada, Billie, and Eun-hye have started a neighborhood babysitting club. To split their earnings, they decided to base it according to how much time they've worked.
Help them out by writing down what time each person started, what time they finished, and how much time they worked based on those.

Elena

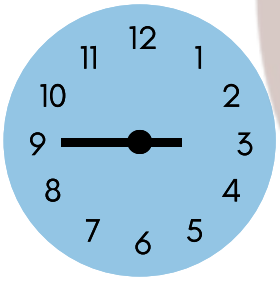

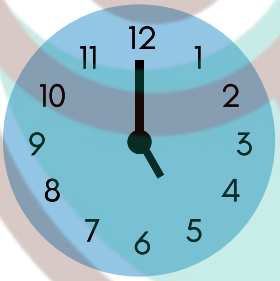

Start: _____ End: _____

Total Time Worked: _____

Jada

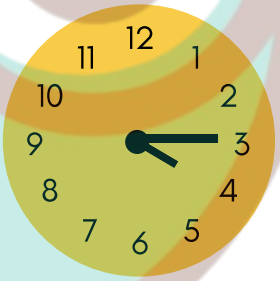

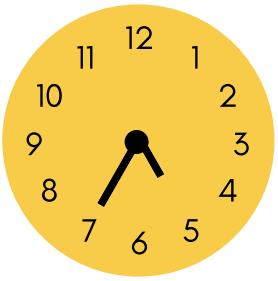

Start: _____ End: _____

Total Time Worked: _____

Billie

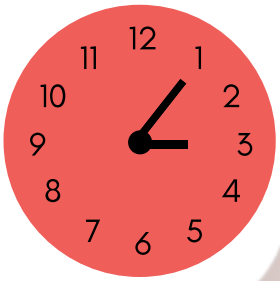

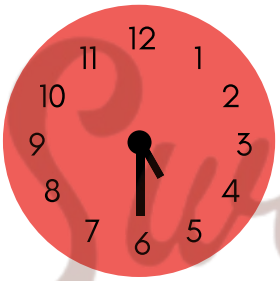

Start: _____ End: _____

Total Time Worked: _____

Eun-hye

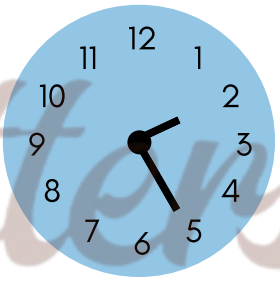

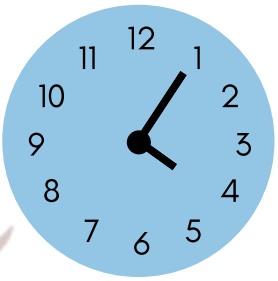

Start: _____ End: _____

Total Time Worked: _____

NAME: _____ TEACHER: _____

CLASS & SECTION: _____ DATE: _____

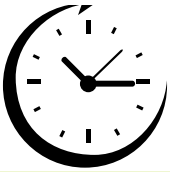

TELL THE TIME

Instructions: Fill in the blanks:

Analog	Digital	Written
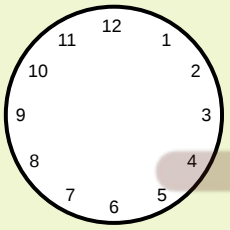	:	Quarter to five
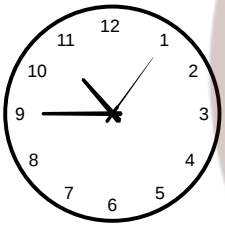	:	
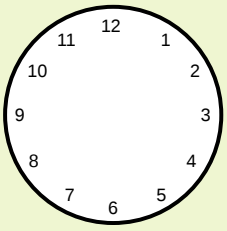	1:15	
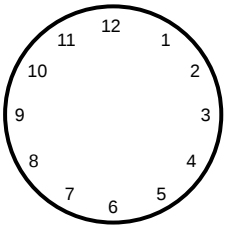	:	Quarter past four
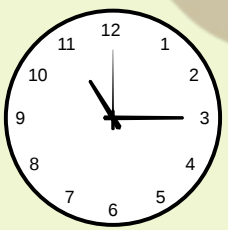	:	

Swotters

NAME: TEACHER:

CLASS & SECTION: DATE:

Telling Time With Lucky

Help Lucky tell what the time is. Draw the hands on the clock for the time indicated.

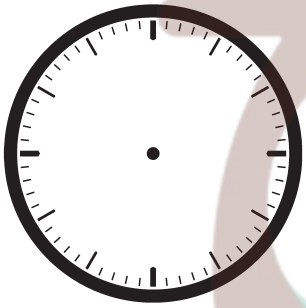

2:20

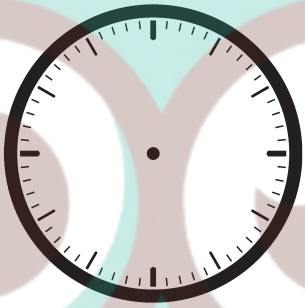

10:25

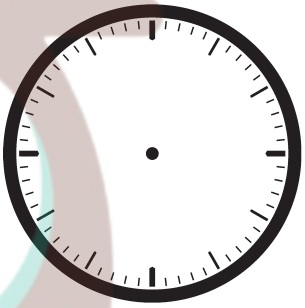

4:50

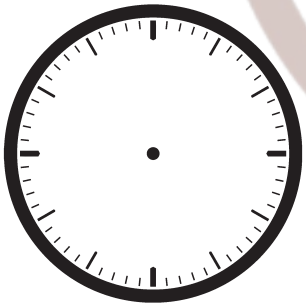

7:30

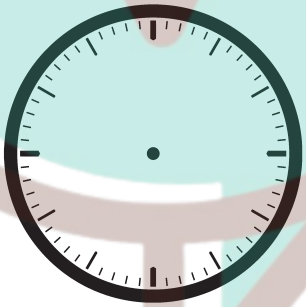

1:10

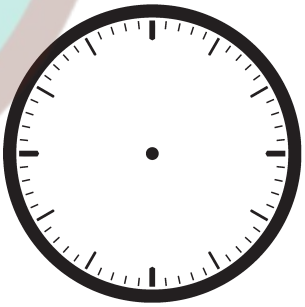

11:55

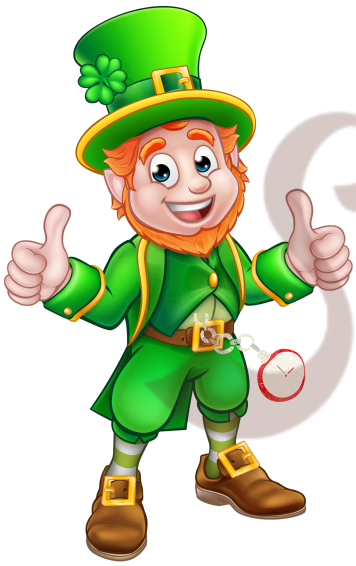

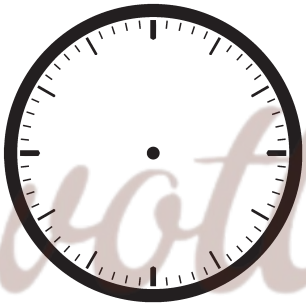

3:05

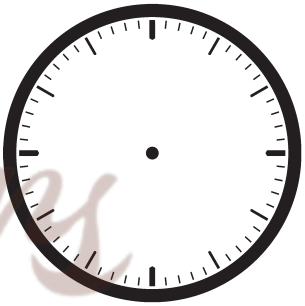

5:15

NAME: _____ TEACHER: _____

CLASS & SECTION: _____ DATE: _____

TELL THE TIME

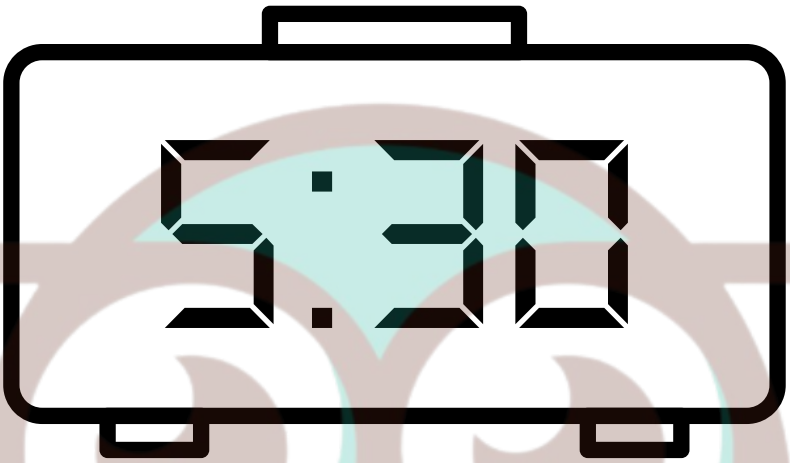

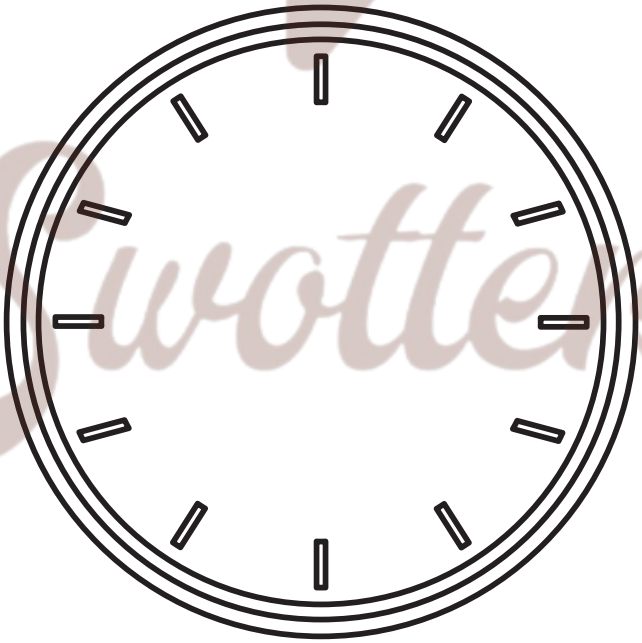

1 Circle the hour in a red pencil.

2 Circle the minutes in a green pencil.

3 Write the numbers on the clock face below.

4 Draw the digital time on the clock face below:

NAME: TEACHER:

CLASS & SECTION: DATE:

Digital Tell the time

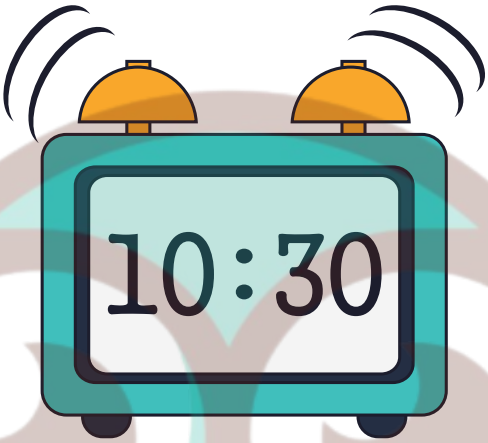

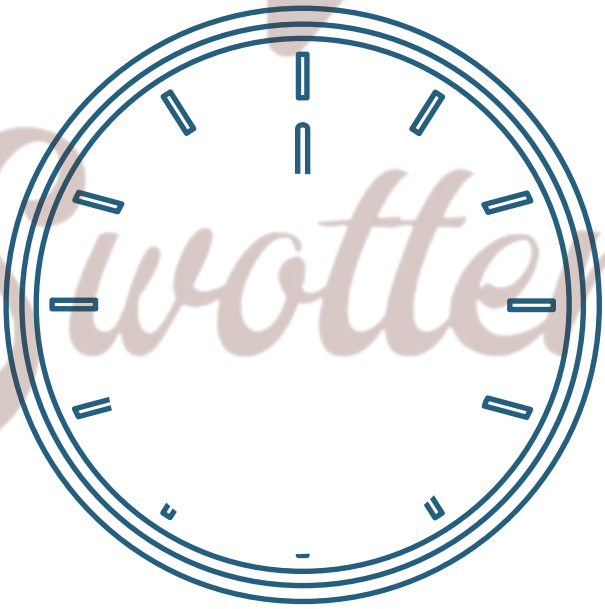

1 Circle the hour in a red color.

2 Circle the minutes in a green color.

3 Write the numbers on the clock face below.

4 Draw the digital time on the clock face below.

NAME: _____ TEACHER: _____

CLASS & SECTION: _____ DATE: _____

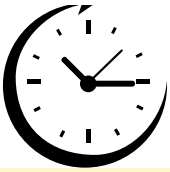

TELL THE TIME

Instructions: Fill in the blanks:

Analog	Digital	Written
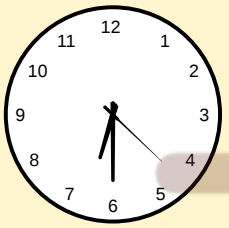	:	_____
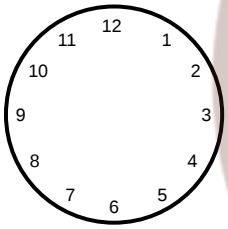	:	Half past two
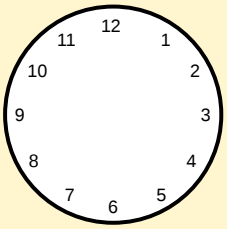	3:30	_____
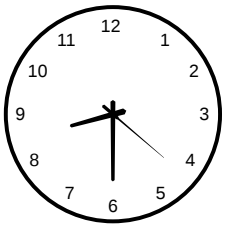	:	_____
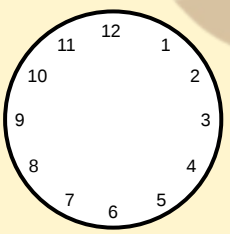	:	Half past one

Swotters

NAME: TEACHER:

CLASS & SECTION: DATE:

Look At The Time

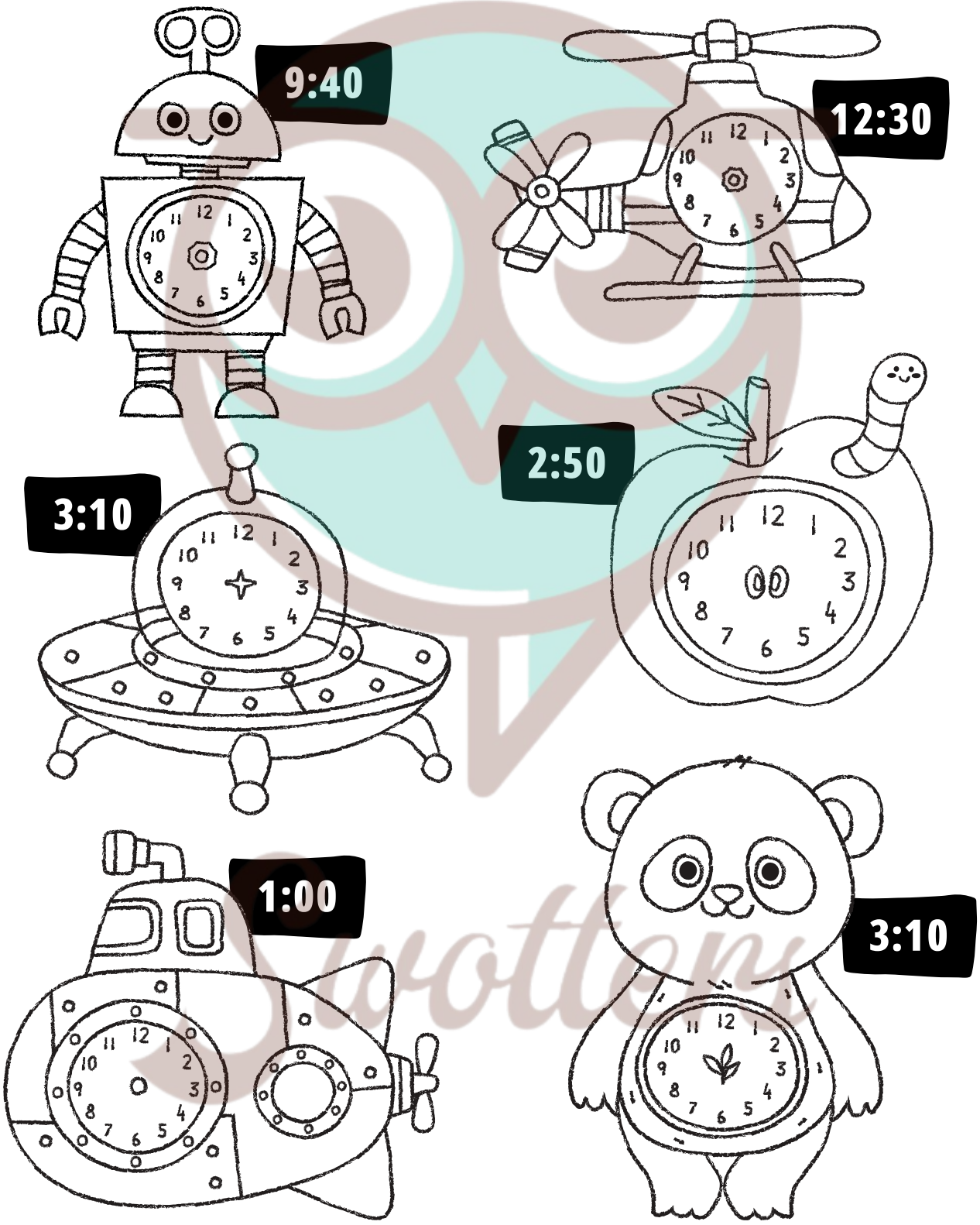

Draw the times on these clocks and color them in.

NAME: TEACHER:

CLASS & SECTION: DATE:

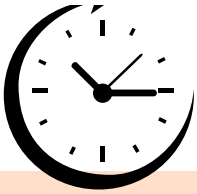

Analog Tell the time

Instructions: Fill in the blanks. Use am or pm.

Analog

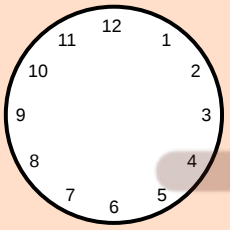

Digital

: am pm

Written

Quarter past midday

Analog

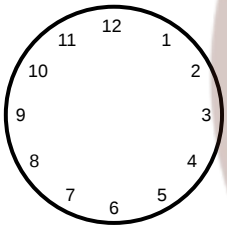

Digital

3:08 am pm

Written

Analog

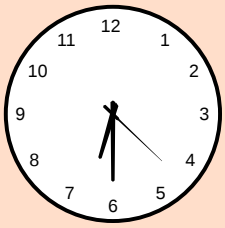

Digital

: am pm

Written

Analog

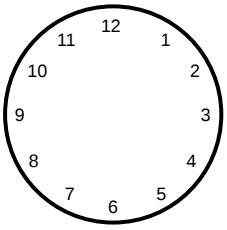

Digital

: am pm

Written

Two in the afternoon

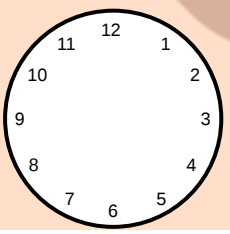

Analog

Digital

10:20 am pm

Written

NAME: TEACHER:

CLASS & SECTION: DATE:

TIME MENTALS

/ 20

Instructions: Call out times for your students to complete:

1 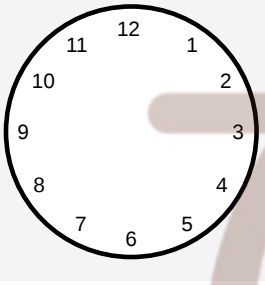

2 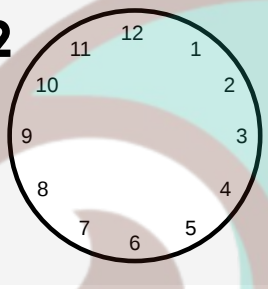

3 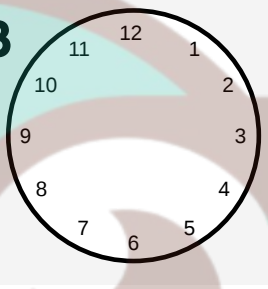

4 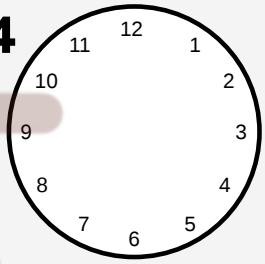

5 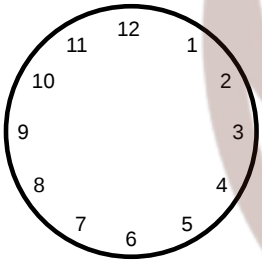

6 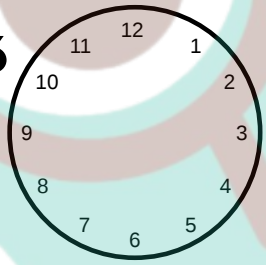

7 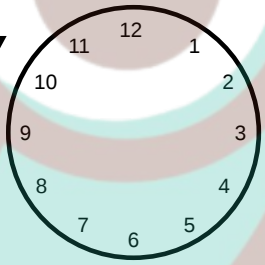

8 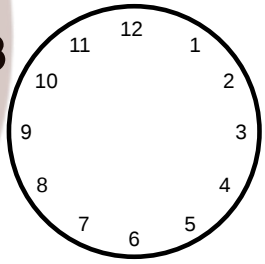

9 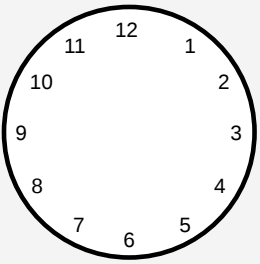

10 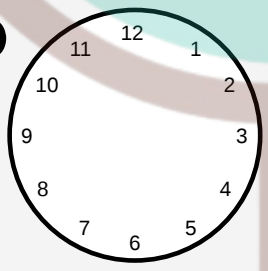

11 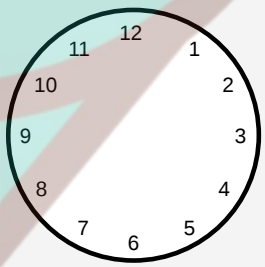

12 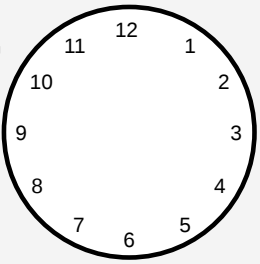

13 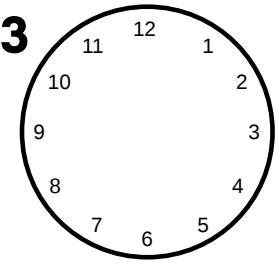

14 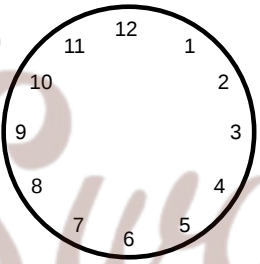

15 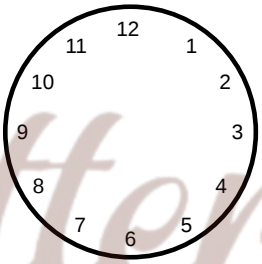

16 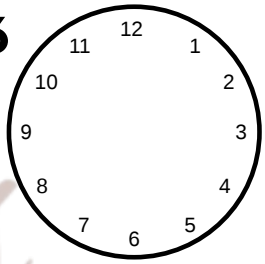

17 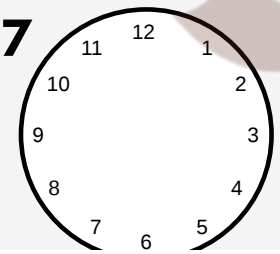

18 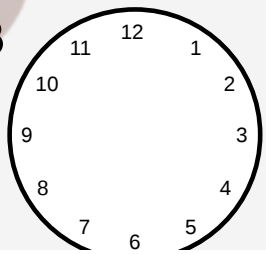

19 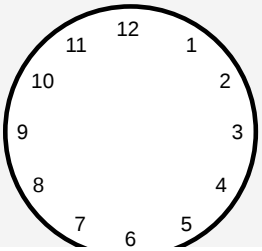

20 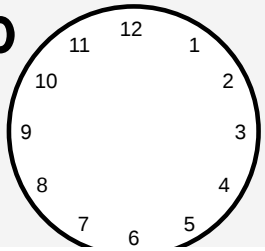

Swotters

NAME: TEACHER:

CLASS & SECTION: DATE:

WHAT TIME IS IT?

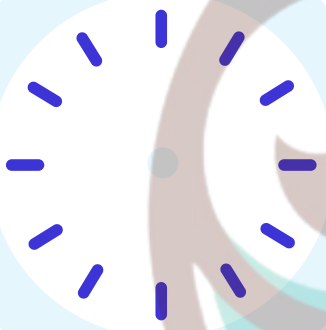

Read the time from the digital clocks. Can you set the correct time on the analog clocks next to them by drawing the correct hands?

04 : 00

11 : 30

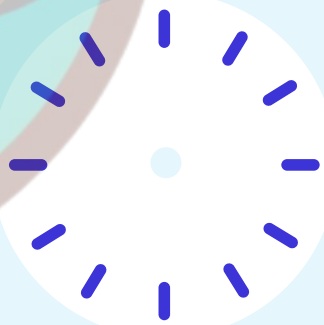

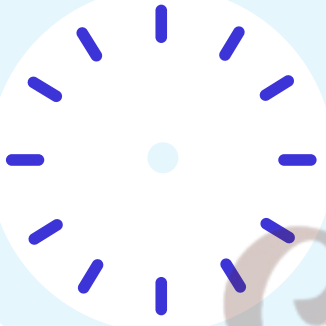

02 : 15

09 : 30

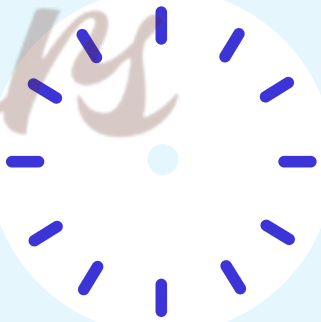

NAME: _____ TEACHER: _____

CLASS & SECTION: _____ DATE: _____

OH, LOOK AT THE TIME!

It's time for a little activity about angles.

Directions: Below are pictures of clocks with two hands that make one angle. Use your protractor to find out if they make an acute or obtuse angle. Remember to double check your answers before you submit your paper!

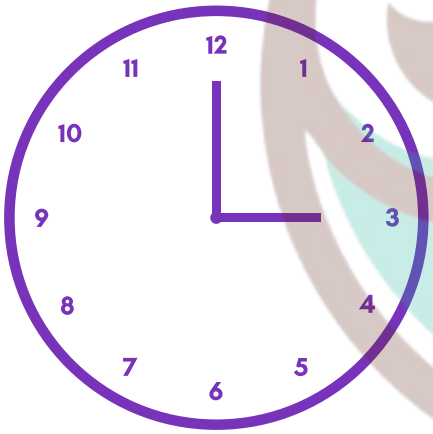

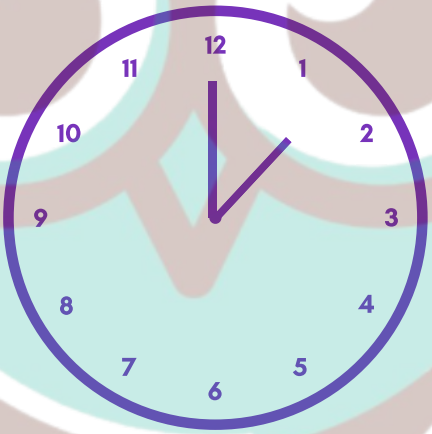

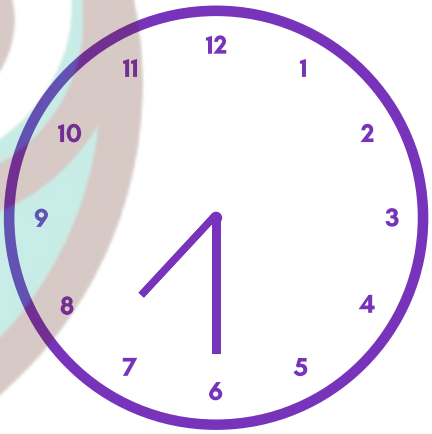

_____ _____ _____

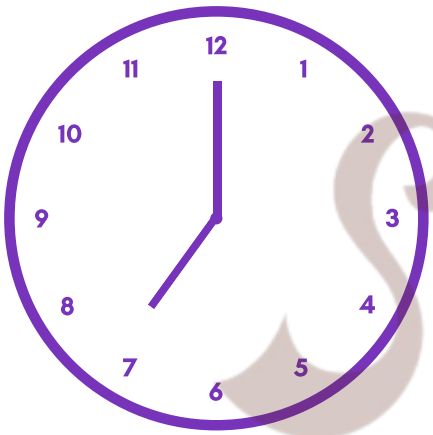

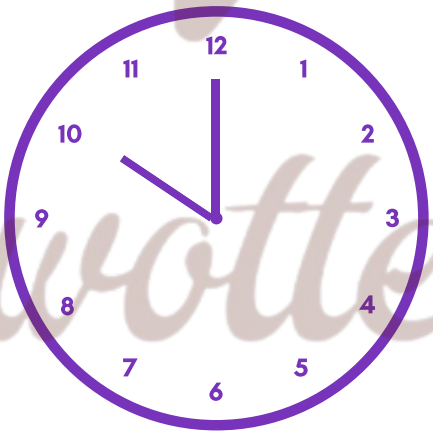

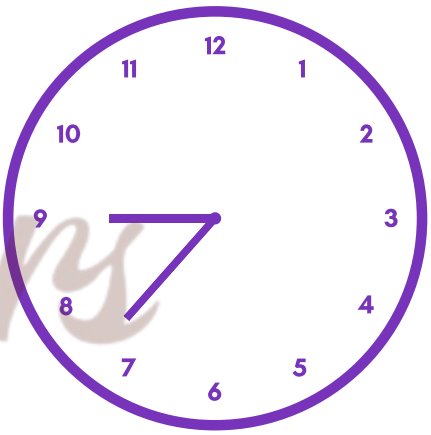

_____ _____ _____

NAME: _____ TEACHER: _____

CLASS & SECTION: _____ DATE: _____

TIME TELLER'S TEST

Draw hands on the clock based on the time indicated below.

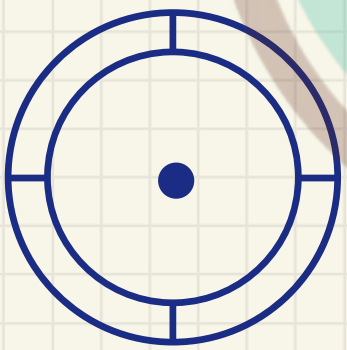

1.

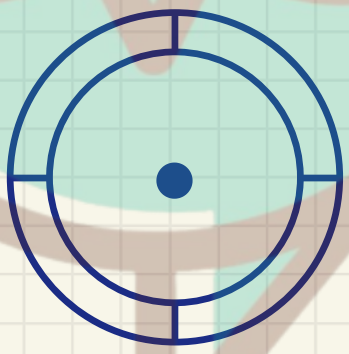

3:03PM

2.

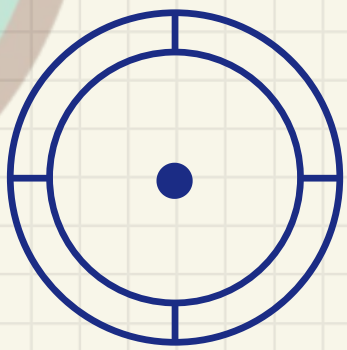

9:20AM

3.

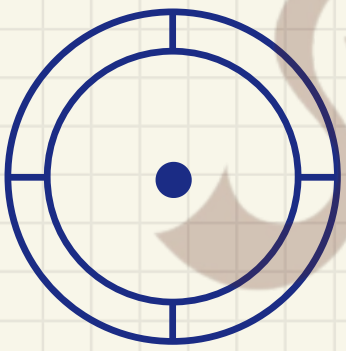

10:10AM

4.

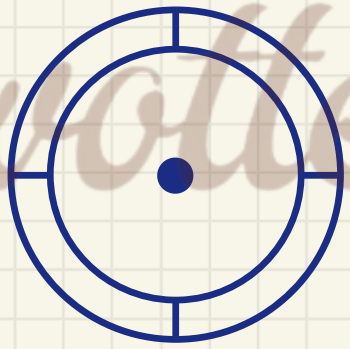

6:50AM

5.

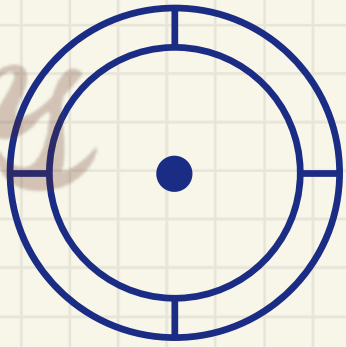

7:01PM

6. 8:30AM

NAME: _____ TEACHER: _____

CLASS & SECTION: _____ DATE: _____

TIME MENTALS

18

Instructions: Call out times for your students to complete:

ANALOG

1 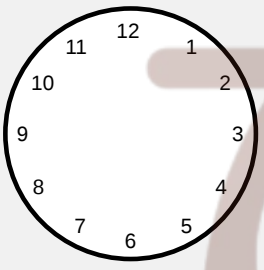

2 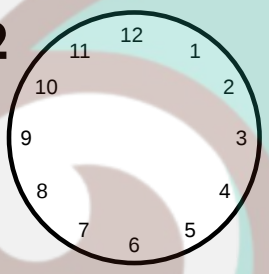

3 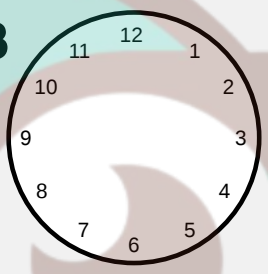

4 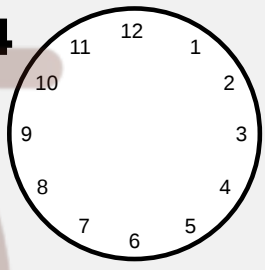

5 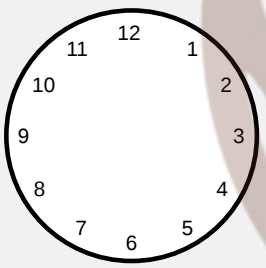

6 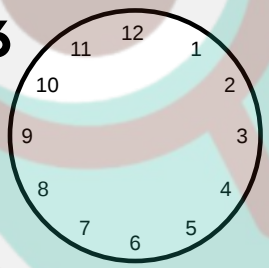

7 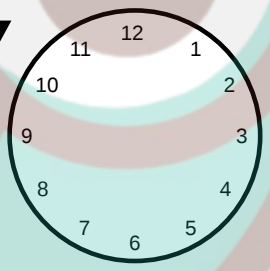

8 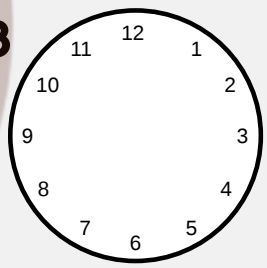

DIGITAL

9 : am pm

10 : am pm

11 : am pm

12 : am pm

13 : am pm

14 : am pm

WRITTEN

15 _____

16 _____

17 _____

18 _____

NAME: TEACHER:

CLASS & SECTION: DATE:

TIME MENTALS

21

Instructions: Call out times for your students to complete:

1	: am pm	2	: am pm
3	: am pm	4	: am pm
5	: am pm	6	: am pm
7	: am pm	8	: am pm
9	: am pm	10	: am pm
11	: am pm	12	: am pm
13	: am pm	14	: am pm
15	: am pm	16	: am pm
17	: am pm	18	: am pm
19	: am pm	20	: am pm
21	: am pm		

Swotters

NAME: _____ TEACHER: _____

CLASS & SECTION: _____ DATE: _____

TELL THE TIME

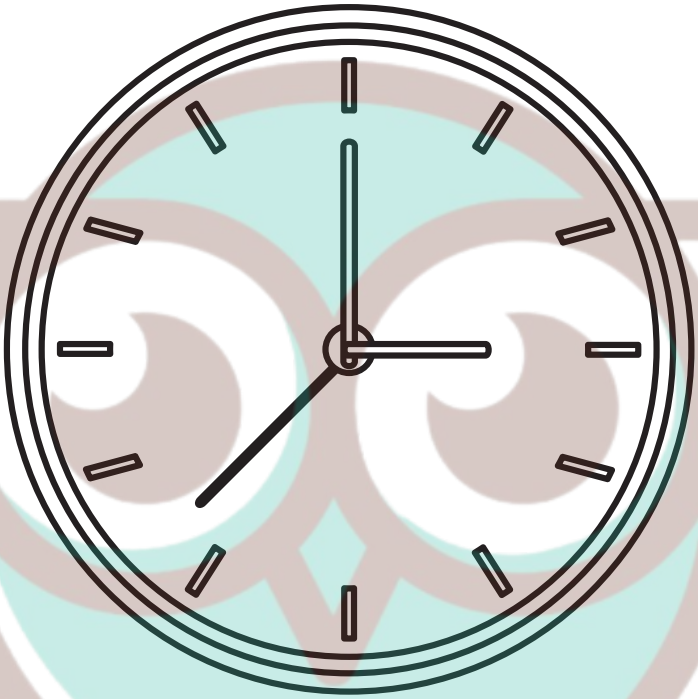

1 Write the numbers around the clock in the correct place.

2 What number is the hour hand on? _____

3 What number is the minute hand on?

_____

4 Which two numbers is the seconds hand between?

_____

5 What is the time? _____

NAME: _____ TEACHER: _____

CLASS & SECTION: _____ DATE: _____

What's the Time?

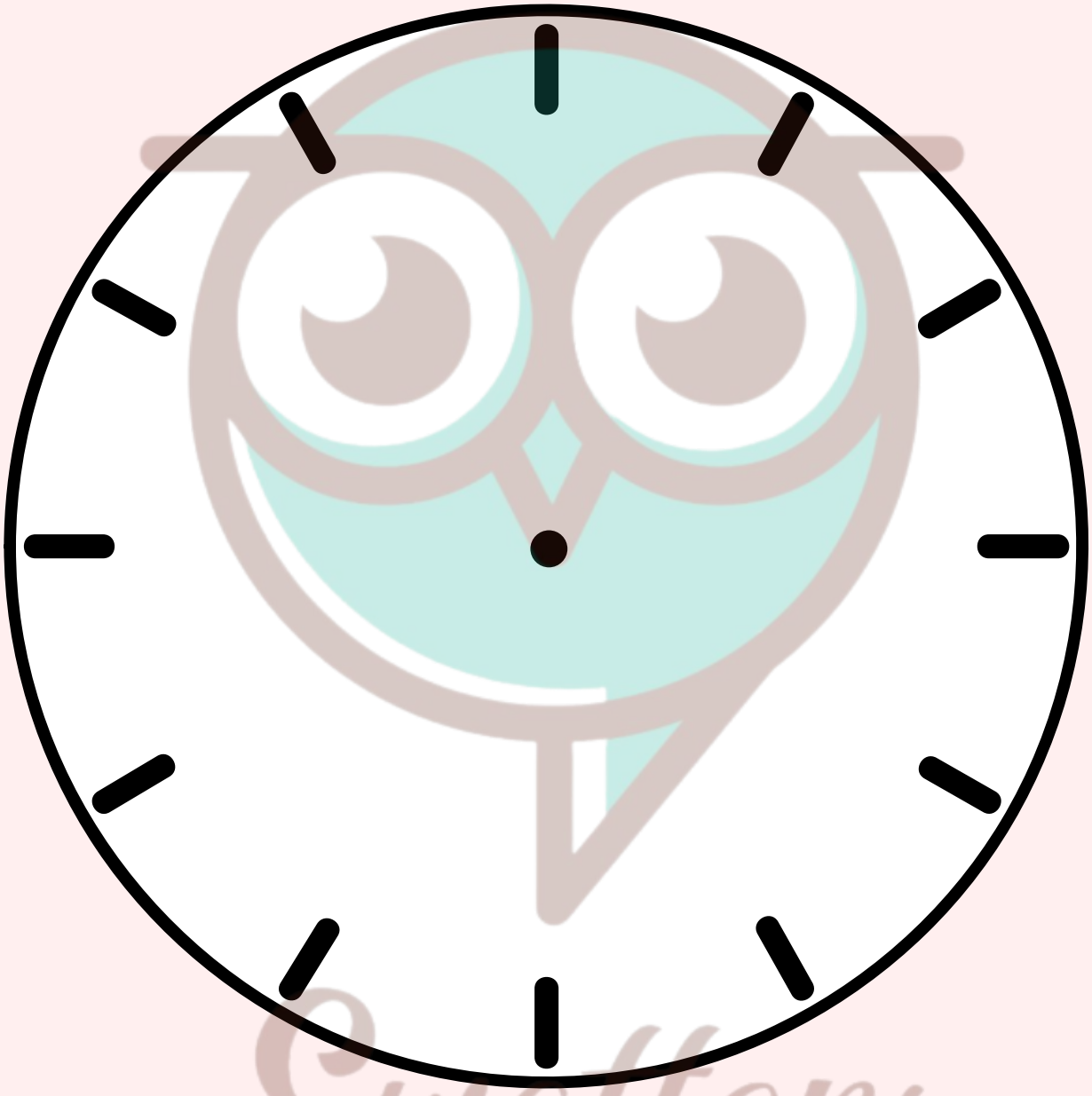

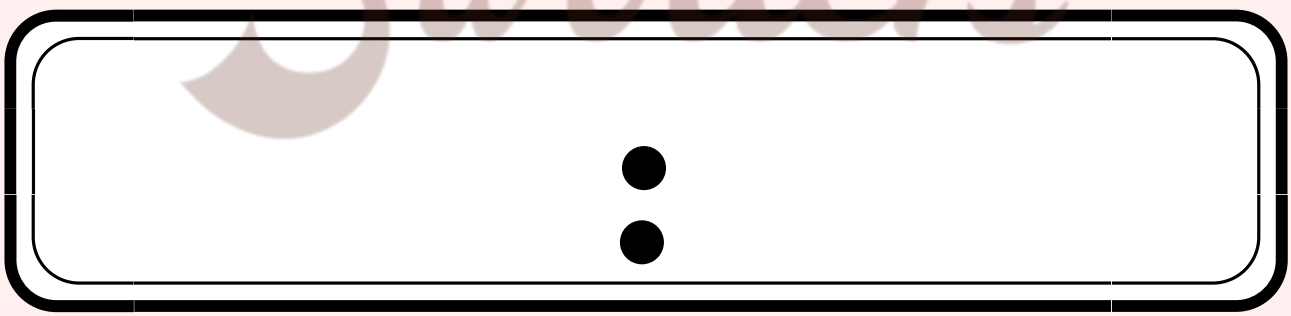

NAME: TEACHER:

CLASS & SECTION: DATE:

TIME: HALF PAST

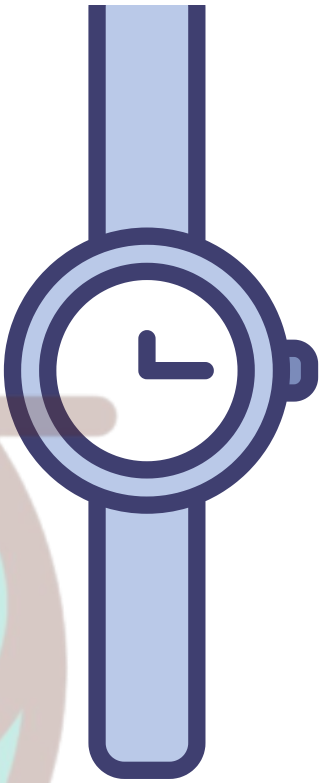

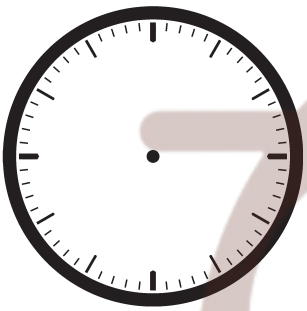

Write the time on the clocks below:

1:30

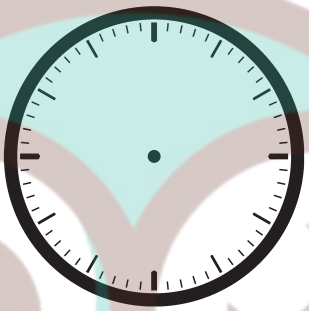

12:30

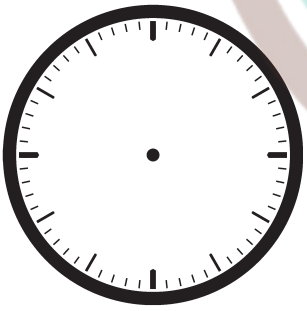

2:30

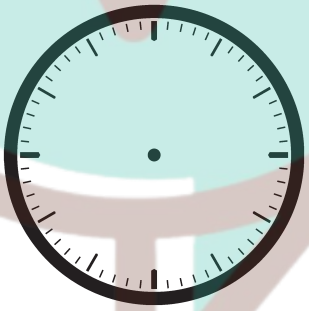

6:30

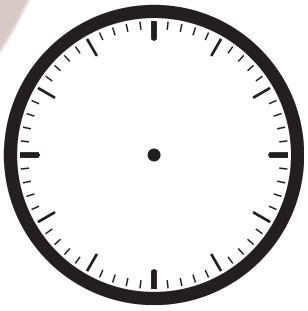

9:30

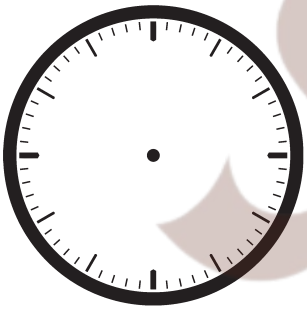

7:30

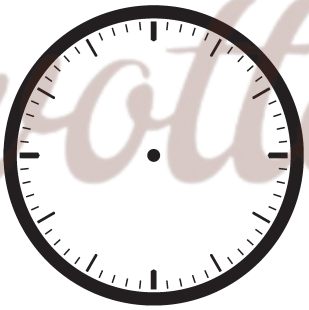

11:30

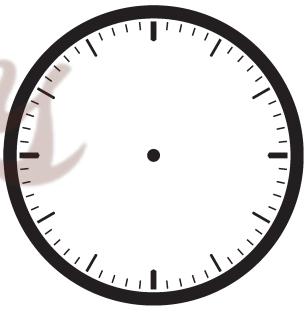

10:30

Swotters

NAME: _____ TEACHER: _____

CLASS & SECTION: _____ DATE: _____

Make your own clock

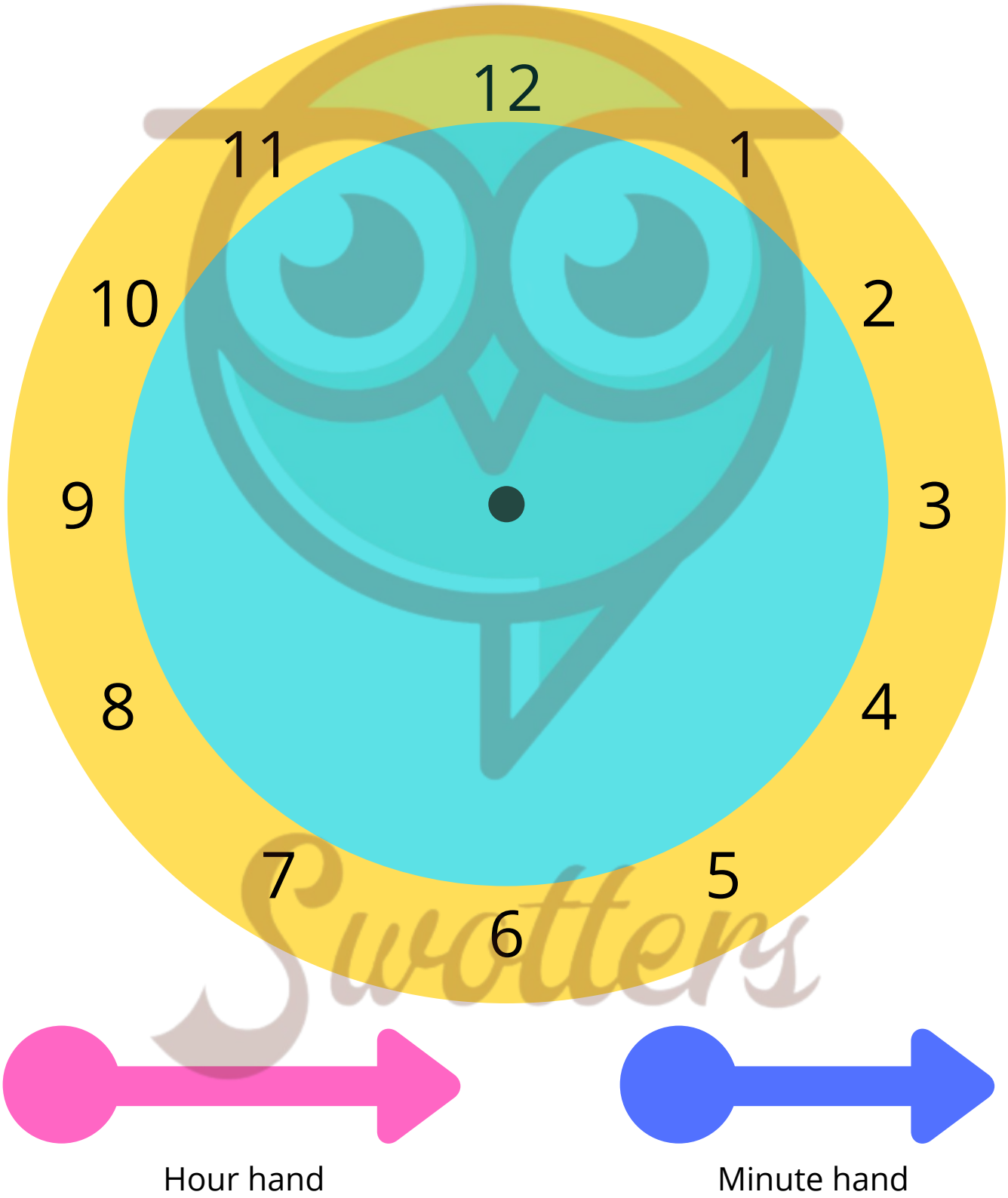

Instructions: Print on cardboard. Cut out the clock below, and fix the clock hands with a paper fastener.

NAME: TEACHER:

CLASS & SECTION: DATE:

TELLING TIME WITH INCHY

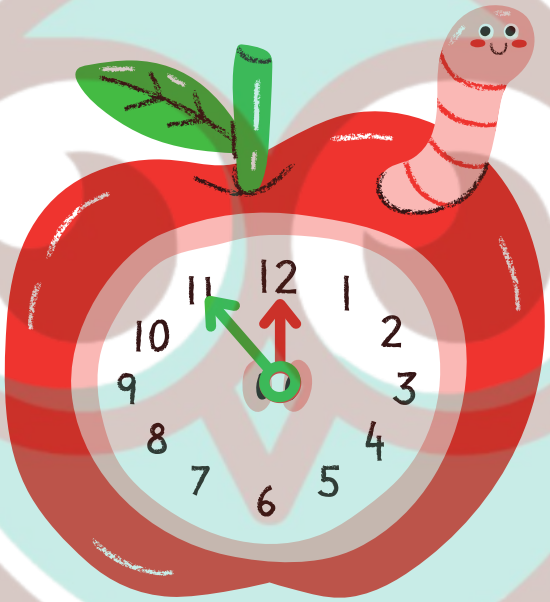

Using two different color crayons draw the hands on the clock to show the time.
If time permits color the clocks.

11:55

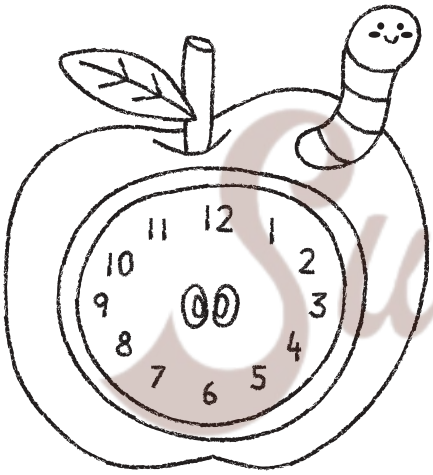

Hour

Minutes

4:05

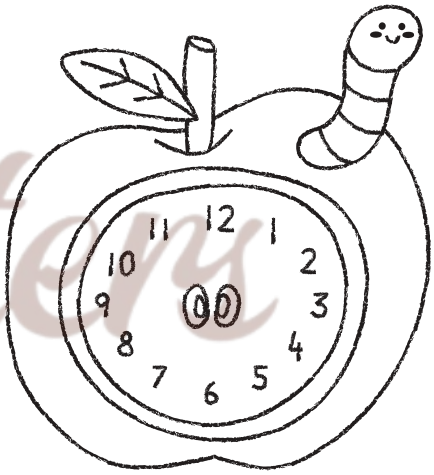

7:10

NAME: TEACHER:

CLASS & SECTION: DATE:

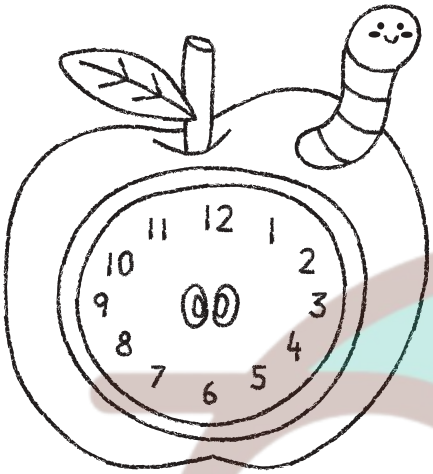

10:30

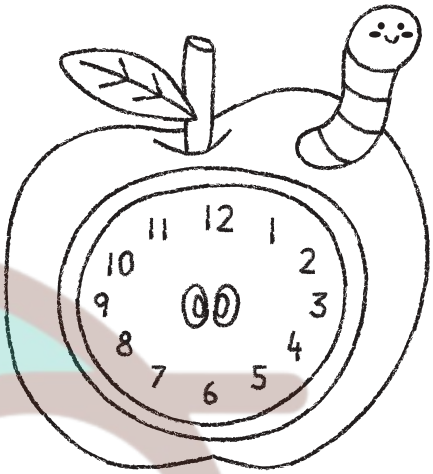

3:15

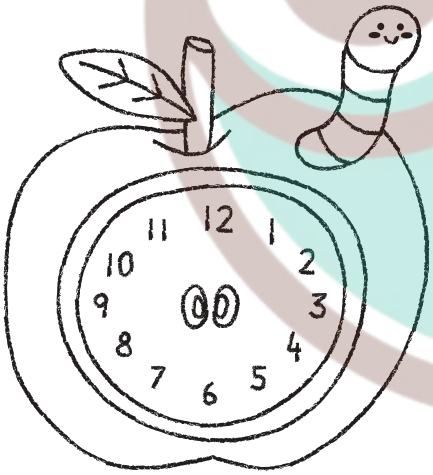

8:25

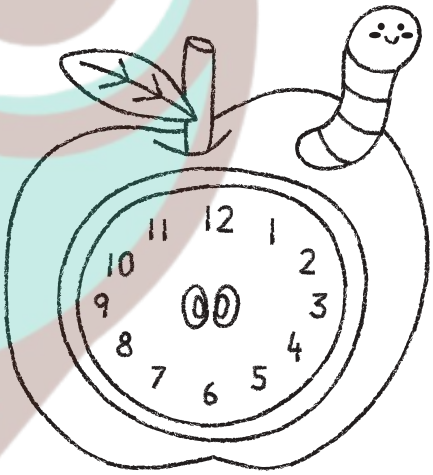

2:45

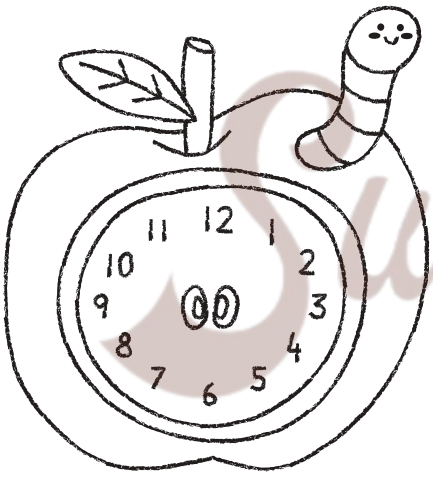

1:05

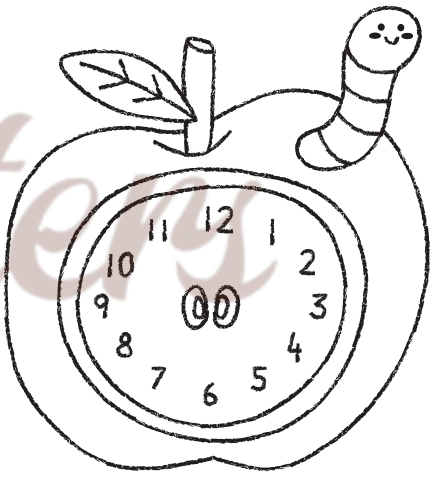

5:40

WWW.SWOTTERSACADEMY.COM

NAME: TEACHER:

CLASS & SECTION: DATE:

ROBOT TIME

Using two different color crayons draw the hands on the clock to show the time.
If time permits color the clocks.

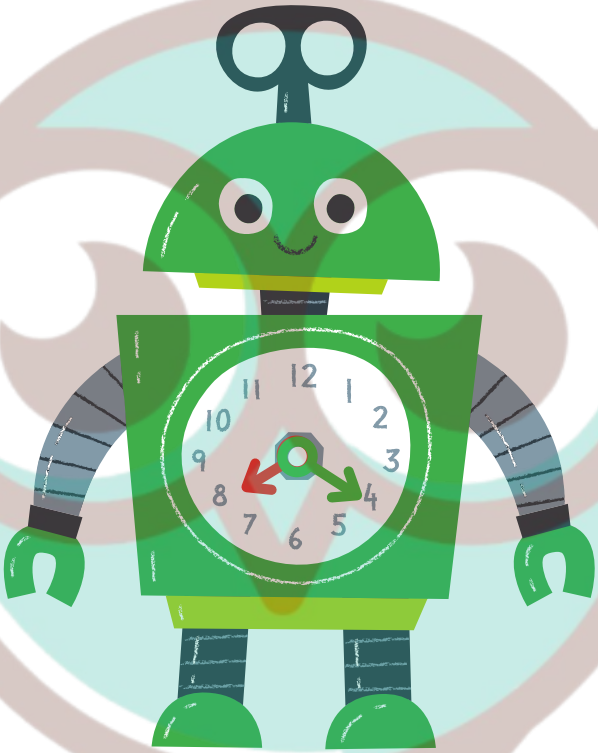

8:20

Hour

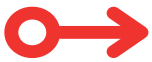

Minutes

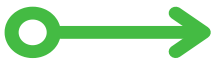

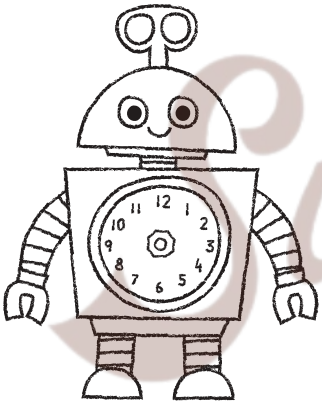

2:10

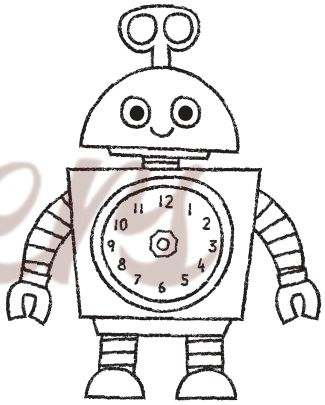

11:40

NAME: _____ TEACHER: _____

CLASS & SECTION: _____ DATE: _____

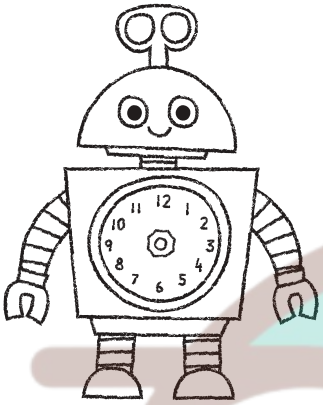

3:15

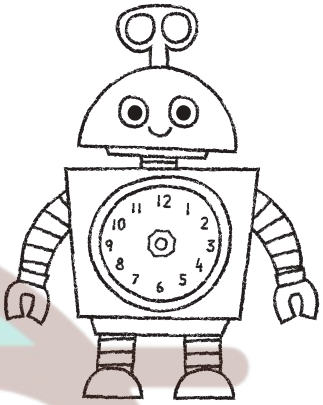

10:20

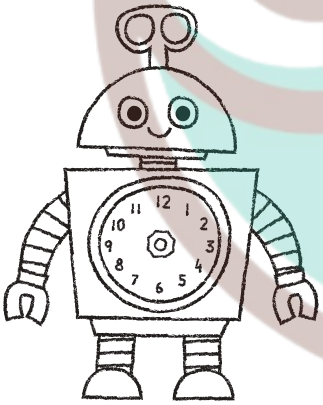

4:25

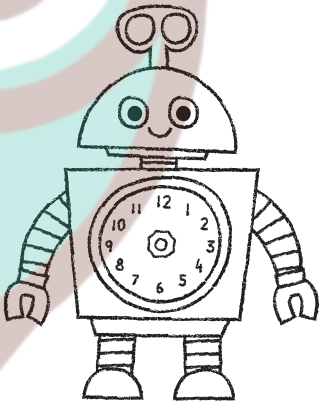

9:00

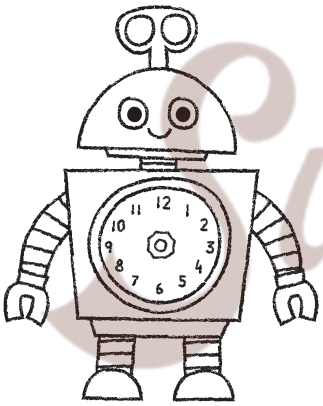

5:45

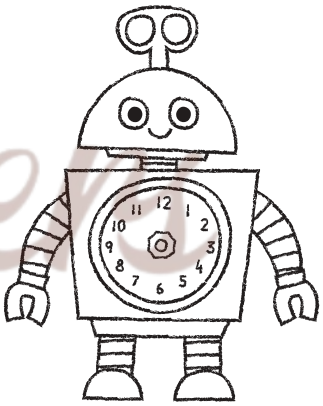

8:40

NAME: TEACHER:

CLASS & SECTION: DATE:

3-2-1 BLAST OFF! WHAT TIME IS IT?

Using two different color crayons draw the hands on the clock to show the time.
If time permits color the clocks.

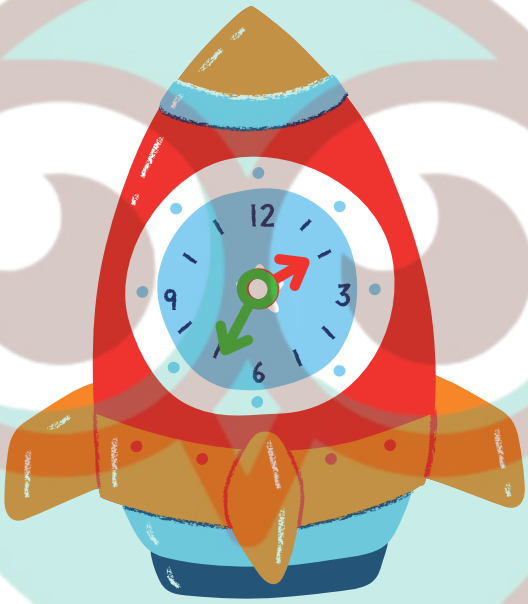

2:35

Hour

Minutes

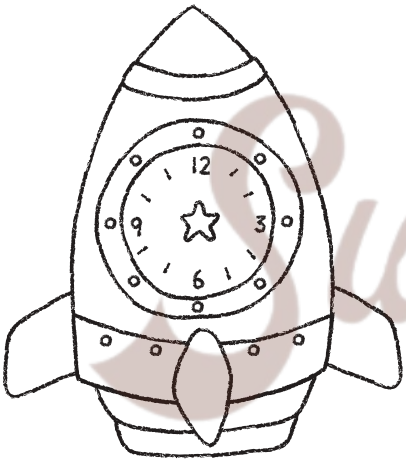

5:05

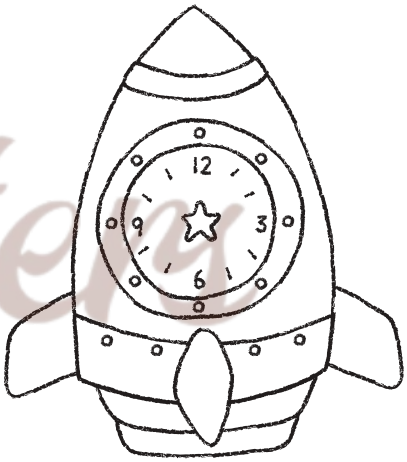

10:10

NAME: _____ TEACHER: _____

CLASS & SECTION: _____ DATE: _____

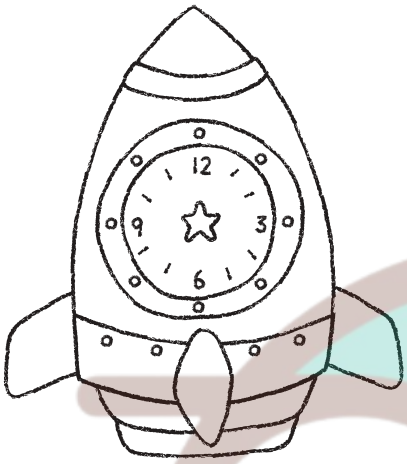

3:10

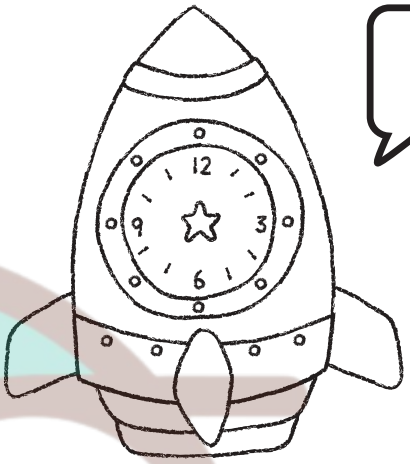

5:15

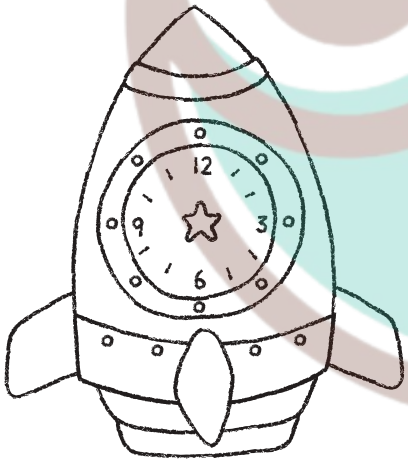

2:30

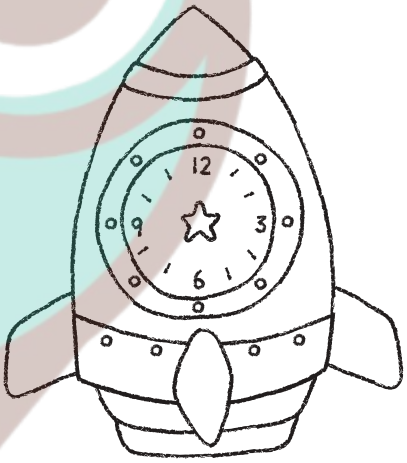

4:15

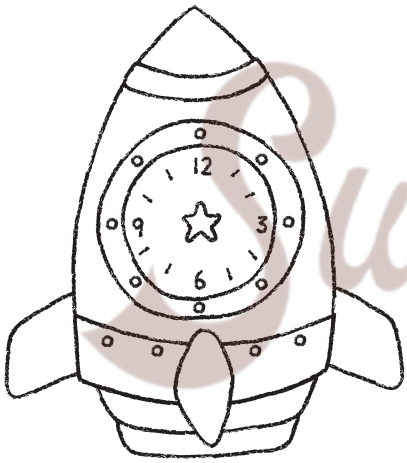

8:50

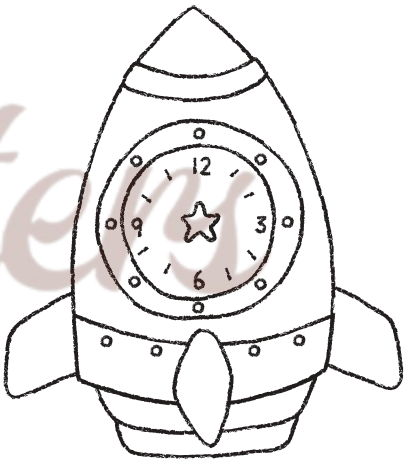

12:30

WWW.SWOTTERSACADEMY.COM

NAME: TEACHER:

CLASS & SECTION: DATE:

Days of the Week

Cut around the days of the week and place them in order.

	Tuesday
	Thursday
	Sunday
	Monday
	Saturday
	Wednesday
	Friday

Swottons

NAME: _____ TEACHER: _____

CLASS & SECTION: _____ DATE: _____

Months of the Year

Cut around the months of the year and place them in order.

	March
	June
	September
	April
	November
	February
	August
	July
	January
	December
	October
	May

NAME: TEACHER:

CLASS & SECTION: DATE:

Seasons of the Year

Cut round each season and place in order from the start of the year.

Winter

Summer

Autumn

Spring

Swotters

NAME: _____ TEACHER: _____

CLASS & SECTION: _____ DATE: _____

Seasons of the Year

Cut round each picture and place on the appropriate season:

Summer

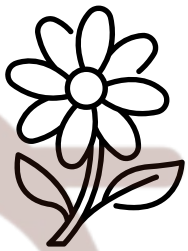

Autumn

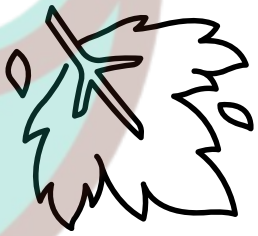

Winter

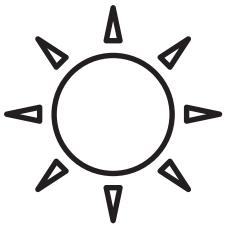

Spring

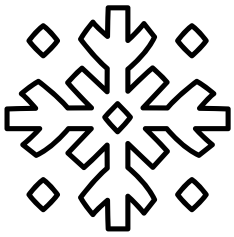

Swotters

NAME: _____ TEACHER: _____

CLASS & SECTION: _____ DATE: _____

Months of the Season

Cut around and paste the months into the correct season:

Summer	March April May
Autumn	December January February
Winter	September October November
Spring	June July August

Swotters